National Numeracy Tests

REASONING

8ER14

First name _____

Last name _____

School _____

Class _____

Date of birth ◯◯ ◯◯ ◯◯◯◯

Date of test ◯◯ 0 5 2 0 1 4

Total score ◯ (maximum 20)

117611

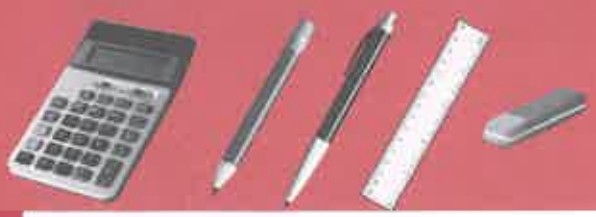

Llywodraeth Cymru
Welsh Government

1

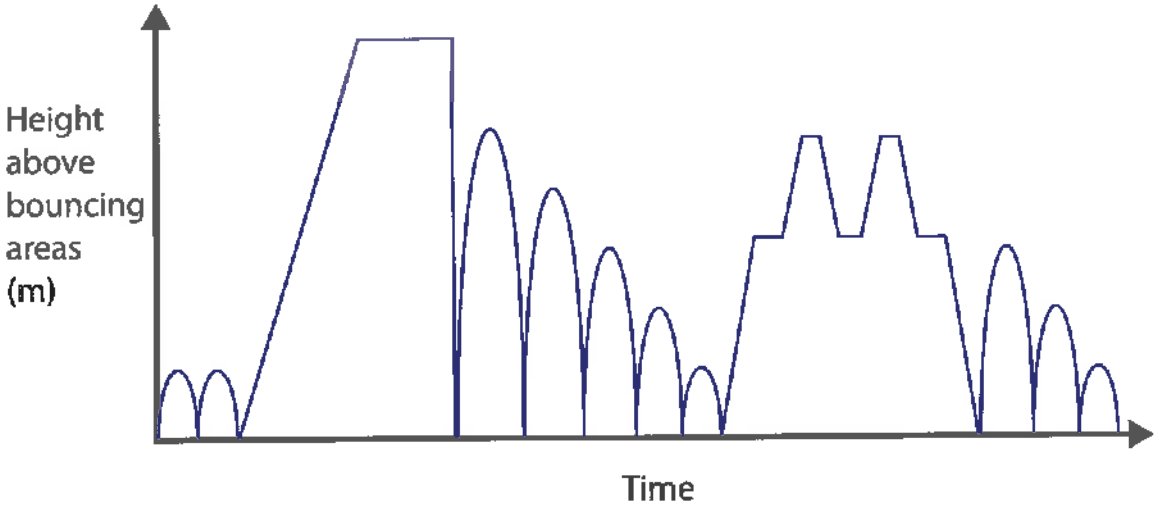

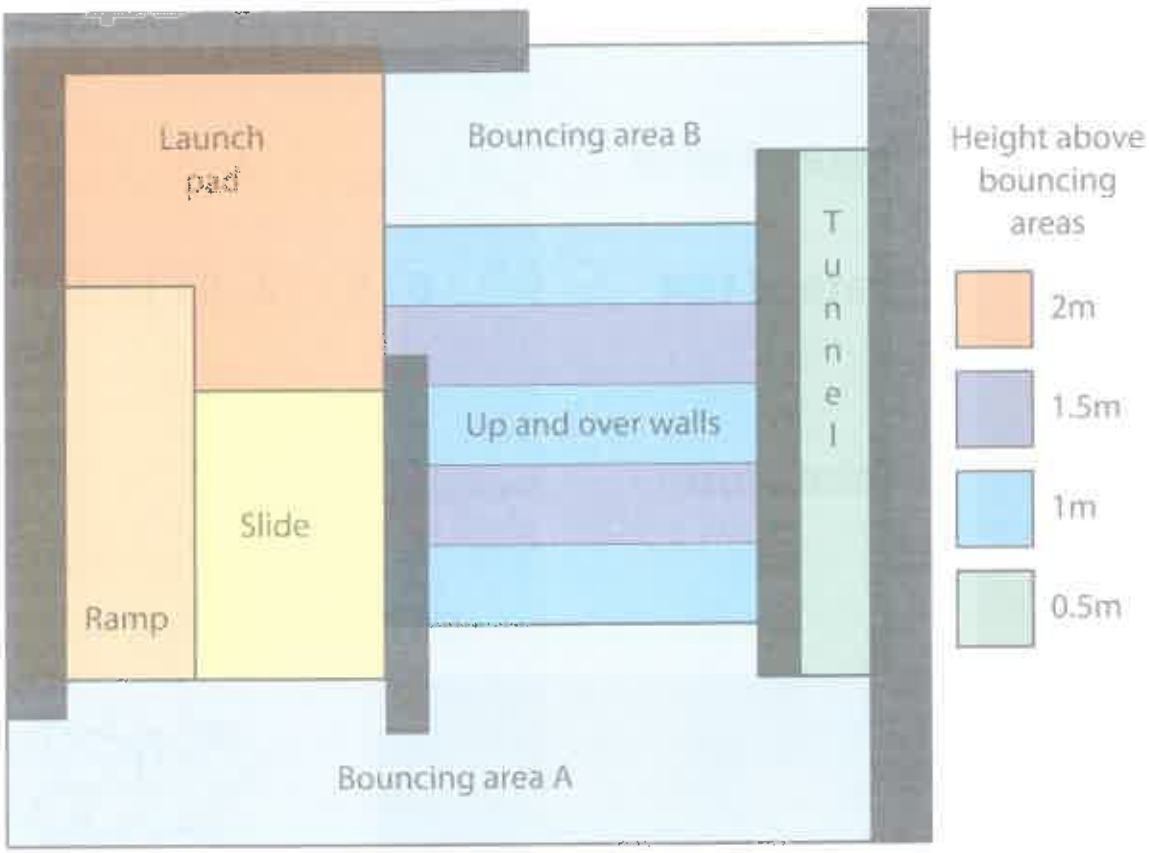

The sketch shows information about David's route on the Mega Bouncer.

Show David's route on the plan.

Use arrows → to show the direction.

2m

The plan below shows Jenny's route on the Mega Bouncer.

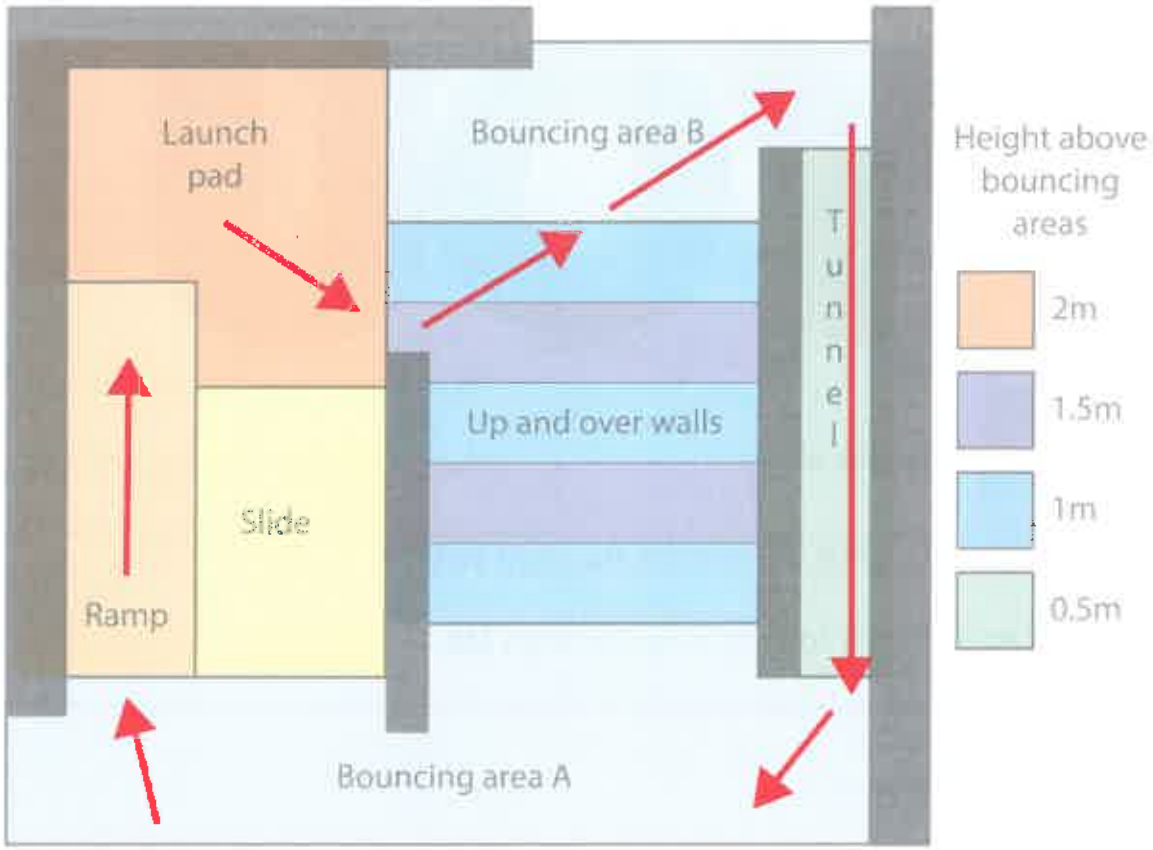

Sketch a graph to show all this information.

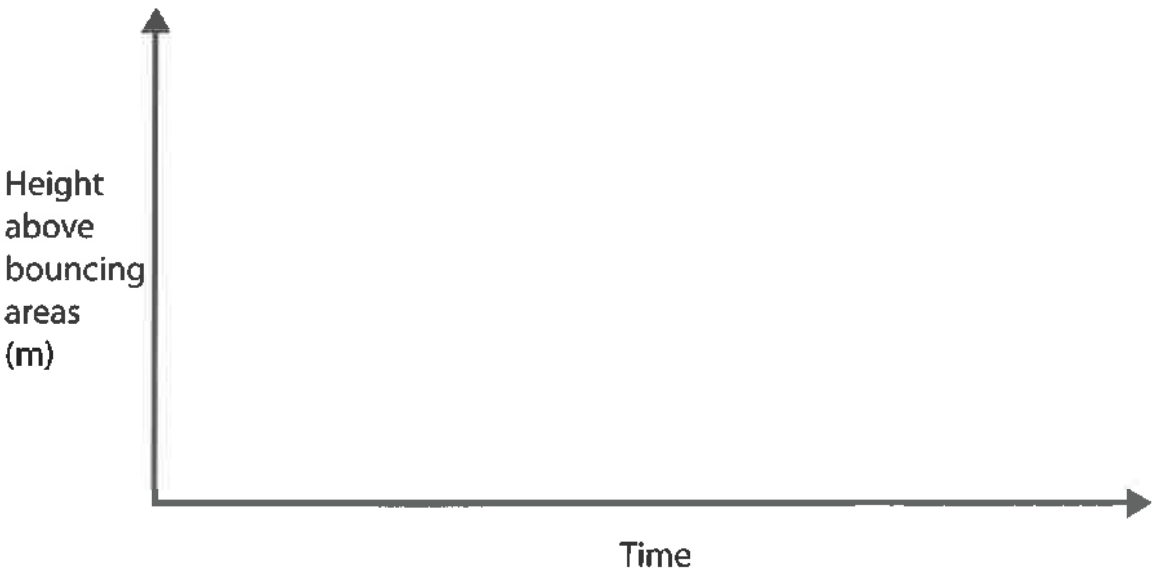

4m

TOTAL

6m

2

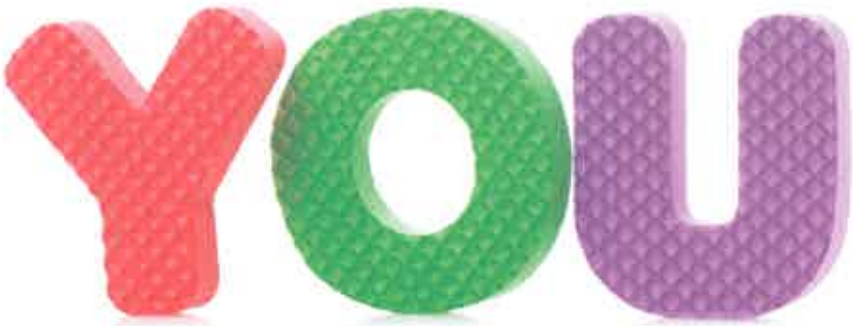

A company sells huge letters.

Each letter is the **same** price.

Altogether, it costs **£58.50** to make the word **YOU**.

Work out how much it costs to make the word **ME**.

£

3m

3

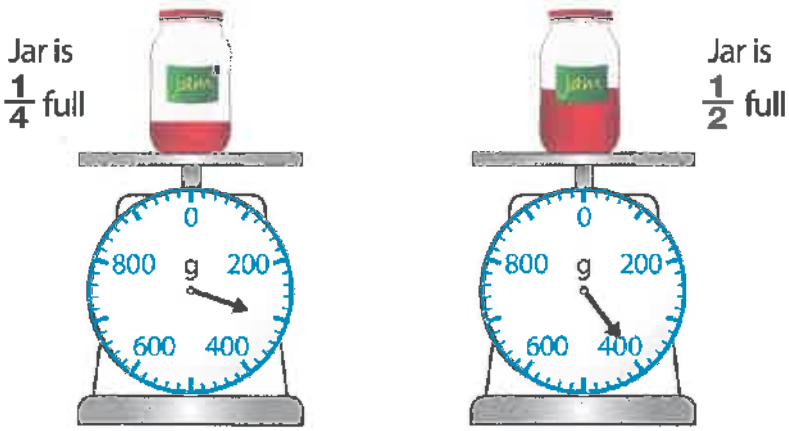

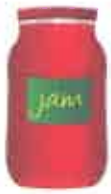

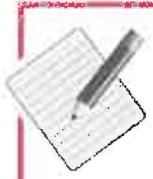

What does a **full** jar of jam weigh?

[Hint: the answer is not 800 grams.]

grams

2m

4

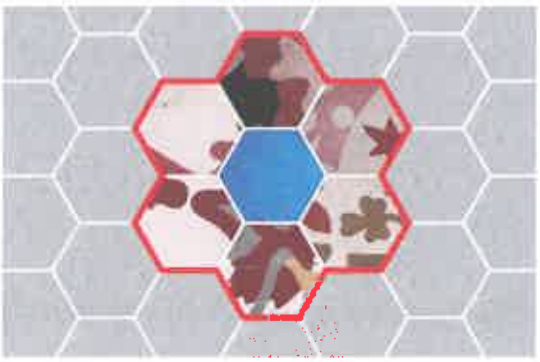

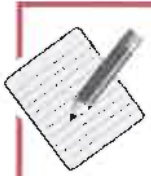

The photograph shows floor tiles that are regular hexagons.

The **perimeter** of the blue tile is **120cm**.

What is the total length of the edges shown in red?

cm

2m

TOTAL

7m

5 Sunscreen helps to protect skin from burning in the sun.

You can work out what **percentage** of the sun's rays is blocked by using the number on the front:

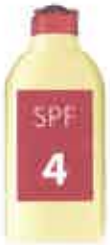

Percentage blocked $= \frac{3}{4} \times 100 = 75\%$

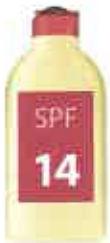

Percentage blocked $= \frac{13}{14} \times 100 = 93\%$

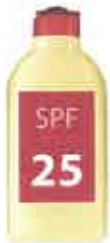

Percentage blocked $= \frac{24}{25} \times 100 = 96\%$

What percentage of the sun's rays is blocked by a sunscreen with **16** on the front?

%

1m

What number on the front will block **90%** of the sun's rays?

2m

6

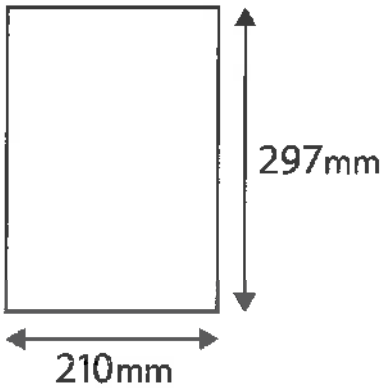

Molly wants to print lots of copies of a photograph onto this A4 sheet of paper.

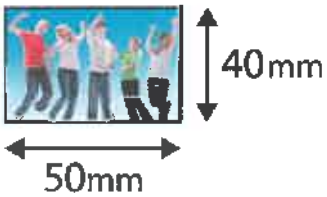

She can print them **all** this way:

Or she can print them **all** this way:

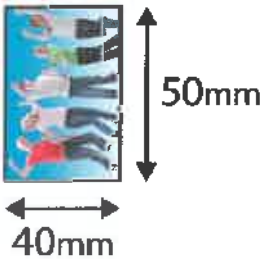

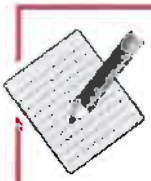

Which way **will** give her the **greater** number of photographs?

Show calculations to explain how you know.

4m

TOTAL

7m